Ampleforth College

Year 7 entry – Academic Scholarship/ Academic Development Award

Mathematics Paper

SPECIMEN PAPER

AMPLEFORTH COLLEGE

The test is 1 hour long.

You may use a calculator for any question in this test.

You will need: pen, pencil, rubber, ruler and a calculator.

Question 1

Here are the ingredients for a cordial used to make a drink.

50g	ginger
1	lemon
1.5	litres of water
900g	sugar

(a) Jenny is going to make this cordial with **25g** of ginger.

How much lemon, water and sugar should she use?

25g	ginger
.....	lemon
.....	litres of water
.....g	sugar

1 mark

1 mark

1 mark

(b) The finished drink should be $\frac{1}{3}$ **cordial** and $\frac{2}{3}$ **water**.
Jenny puts **100ml** of cordial in a glass.

How much water should she put with it?

..... ml

1 mark

Question 2

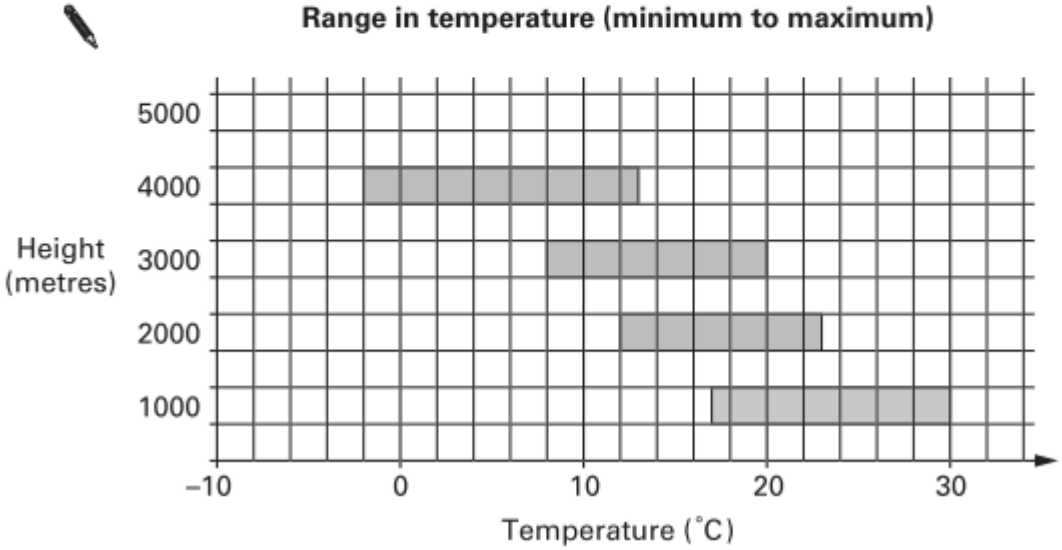

There are high mountains in Nepal.

At different heights, the temperature is different.

The graph shows information about temperatures in one month.

For example:

At 1000 metres, the maximum temperature is 30°C.

(a) At **3000** metres, what is the **minimum** temperature?

.....°C

1 mark

(b) At **5000** metres, the minimum temperature is **–3°C**.

The **range** in temperature is **15°C**.

On the graph above, draw a bar to show this information.

2 marks

Question 3

(a) A pupil measured the angles in a triangle.

She said:

The angles are 30°, 60° and 100°

Could she be correct? Tick (✓) Yes or No.

☐ Yes ☐ No

Explain your answer.

1 mark

(b)

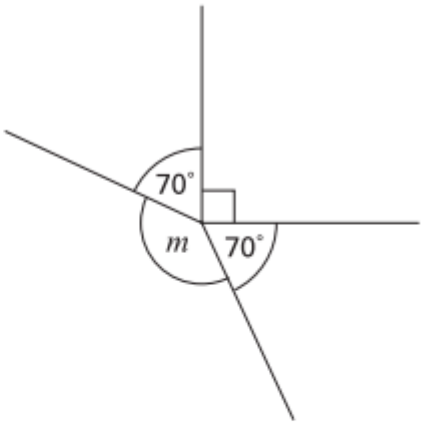

This diagram is not drawn accurately.

Calculate the size of angle m

Show your working.

..... °

2 marks

Question 4

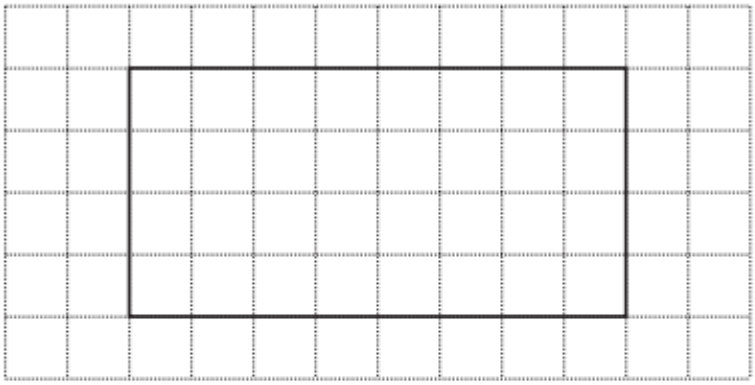

The square grid below shows a **quadrilateral** that has **four right angles**.

(a)

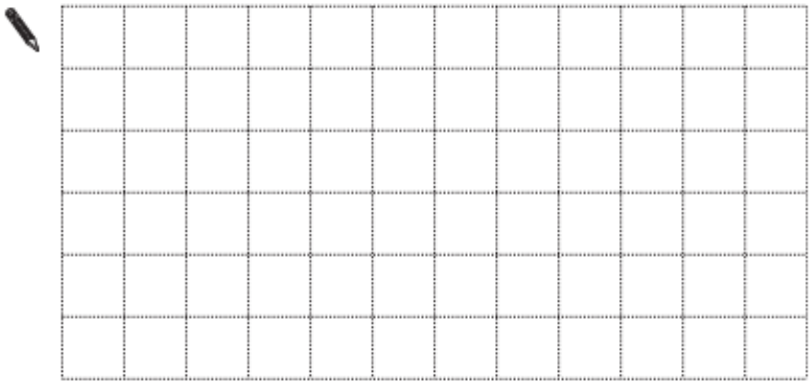

Draw a quadrilateral that has exactly **two** right angles.

1 mark

(b)

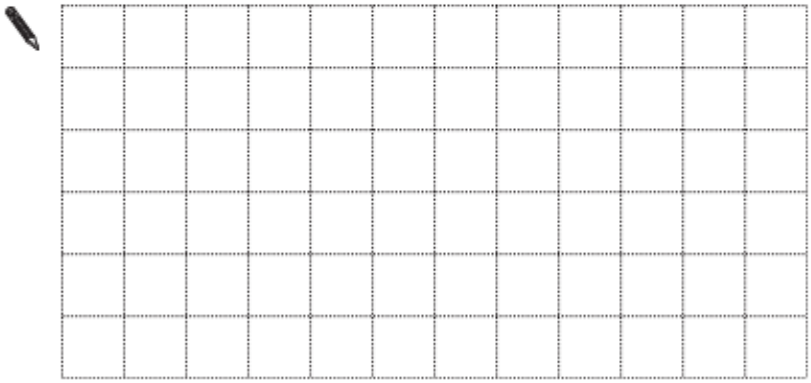

Draw a quadrilateral that has exactly **one** right angle.

1 mark

Question 5

(a)

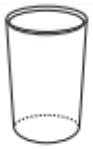

A glass holds **225 ml**.

225 ml

An adult needs about **1.8 litres** of water each day to stay healthy.

How many glasses is that?

Show your working.

..... 2 marks

(b) An adult weighs **80 kg**.

60% of his total mass is water.

What is the mass of this water?

..... kg 1 mark

Question 6

The diagram shows part of a number grid. The grid has 6 columns.

All the **prime numbers** in the grid are **circled**.

43	44	45	46	47	48
37	38	39	40	41	42
31	32	33	34	35	36
25	26	27	28	29	30
19	20	21	22	23	24
13	14	15	16	17	18
7	8	9	10	11	12
1	2	3	4	5	6

column X column Y

(a) 35 is not circled.

Explain why 35 is **not** a prime number.

1 mark

Question 6 CONTINUED

(b) There are no prime numbers circled in column Y.

Explain how you know there will **never** be a prime number in column Y.

1 mark

(c) There is one prime number circled in column X.

Explain how you know there will **never** be another prime number in column X.

1 mark

Question 7

Find the values of t and r

$$\frac{2}{3} = \frac{t}{6}$$

$t =$ .....

1 mark

$$\frac{2}{3} = \frac{5}{r}$$

$r =$ .....

1 mark

Question 8

(a)

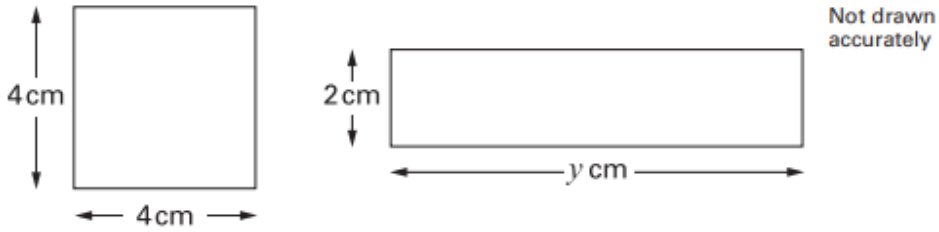

The square and the rectangle below have the **same area**.

Work out the value of y

y = ... cm

1 mark

(b)

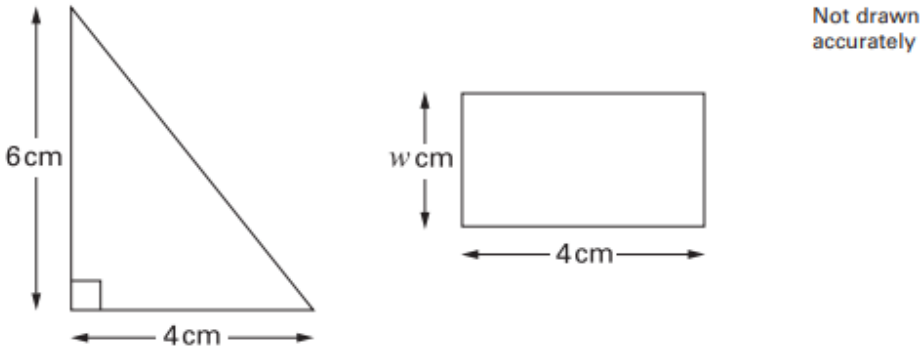

The triangle and the rectangle below have the **same area**.

Work out the value of w

Show your working.

w = ... cm

2 marks

Question 9

(a) In 1976 the average yearly wage was **£3275**

On average, people spent **17%** of £3275 on their family holiday.

How much is 17% of £3275?

Show your working.

£

2 marks

(b) In 2001 the average yearly wage was **£21842**

On average, people spent **£1644** on their family holiday.

What percentage of the average yearly wage is that?

Show your working.

..... %

2 marks

Question 10

There are **20 questions** in a quiz.

A **correct** answer scores **2 points**. An **incorrect** answer **loses 1 point**.

A question not answered scores 0 points. A negative total is possible.

(a) What are the maximum and minimum points you could get on the quiz?

maximum ..... minimum .....

1 mark

(b) A pupil answers **10** of the 20 questions.

8 are correct.

How many points does he score?

.....

1 mark

(c) Complete the table to show 3 different ways to score **24 points**.

Number of answers that are correct	Number of answers that are incorrect	Number of questions that are not answered
12	0	8

2 marks

Question 11

(a)

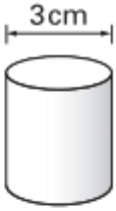

The cross-section of a cylindrical cotton reel is a circle.

The **diameter** of this circle is **3 cm**.

What is the **circumference** of this circle?

..... cm

1 mark

(b)

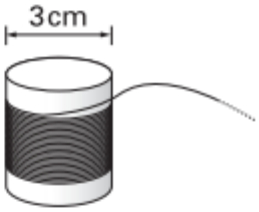

91 metres of cotton goes round the cotton reel.

About how many times does the cotton go round the reel?

Show your working, and give your answer to the **nearest ten**.

.....

2 marks

Question 12

(a)

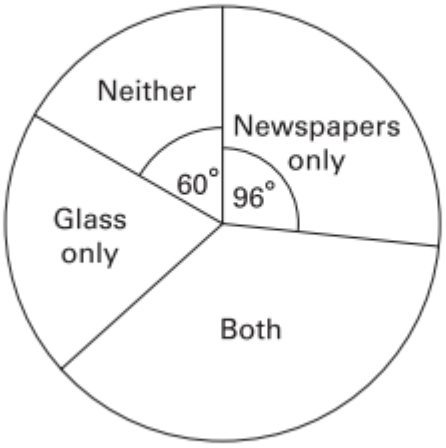

A teacher asked her pupils if they recycled newspapers and glass.

The pie chart shows the results.

5 pupils answered 'Neither'.

How many pupils answered 'Newspapers only'?

Show your working.

..... pupils

2 marks

Question 12 CONTINUED

(b) The teacher asked a **different class** if they recycled newspapers and glass.

There were **24 pupils** in the class.

9 pupils answered 'Newspapers only'.

On a pie chart, what would the angle be for the sector 'Newspapers only'?

Show your working.

°

2 marks

Question 13

Paul is 14 years old.

His sister is exactly **6 years younger**, so this year she is 8 years old.

This year, the ratio of Paul's age to his sister's age is 14 : 8

14 : 8 written as simply as possible is **7 : 4**

(a) When Paul is **21**, what will be the ratio of Paul's age to his sister's age?

Write the ratio as simply as possible.

..... : .....

1 mark

(b) When his sister is **36**, what will be the ratio of Paul's age to his sister's age?

Write the ratio as simply as possible.

..... : .....

1 mark

(c) Could the ratio of their ages ever be **7 : 7**?

Tick (✓) Yes or No.

Yes ☐ No ☐

Explain how you know.

1 mark

Question 14

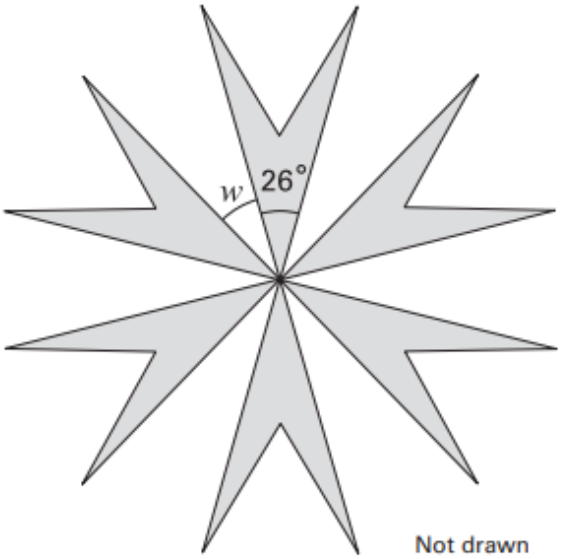

This pattern has rotation symmetry of order 6

What is the size of angle w ?

Show your working.

Not drawn accurately

..... °

2 marks

Question 15

Doctors sometimes use this formula to calculate how much medicine to give a child.

$$c = \frac{ay}{12 + y}$$

c is the correct amount for a child, in ml

a is the amount for an adult, in ml

y is the age of the child, in years

A child who is **4 years old** needs some medicine.

The amount for an adult is **20 ml**.

Use the formula to work out the correct amount for this child.

You **must** show your working.

. . . . . .

. . . . . .

2 marks

Question 16

The information in the box describes three different squares, A, B and C.

The **area** of square A is **36 cm^2**
The **side length** of square B is **36 cm**
The **perimeter** of square C is **36 cm**

Put squares A, B and C in order of size, starting with the smallest.

You **must** show calculations to explain how you work out your answer.

....

smallest largest

2 marks